Excerpt from Beast Academy 1B. (C) 2022 BeastAcademy.com

PRACTICE Fill in the diagrams with the animals given. You can write just ***the first letter*** of each animal to save room.

All birds have beaks, but did you know that turtles have beaks, too? Write the animals where they belong in the diagram.

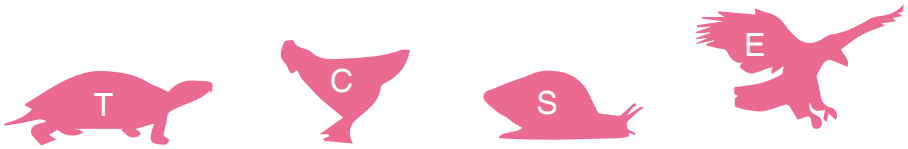

93. Turtle **94.** Chicken **95.** Snail **96.** Eagle

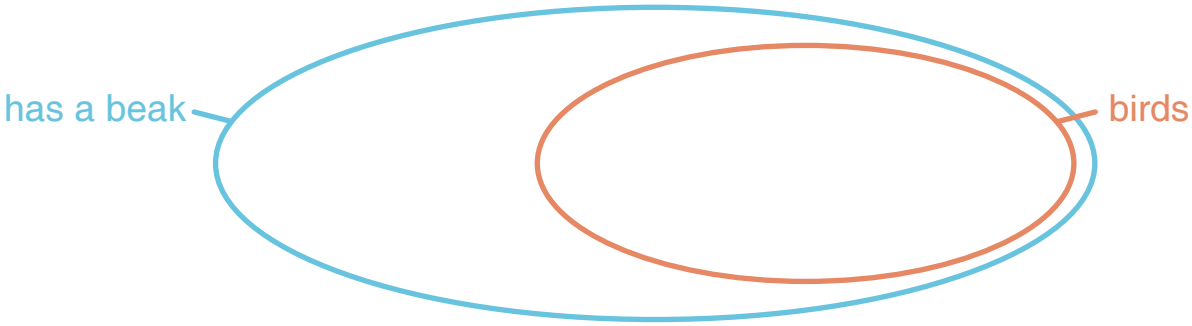

Write the animals where they belong in the diagram.

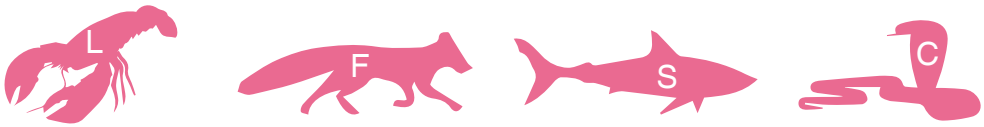

97.

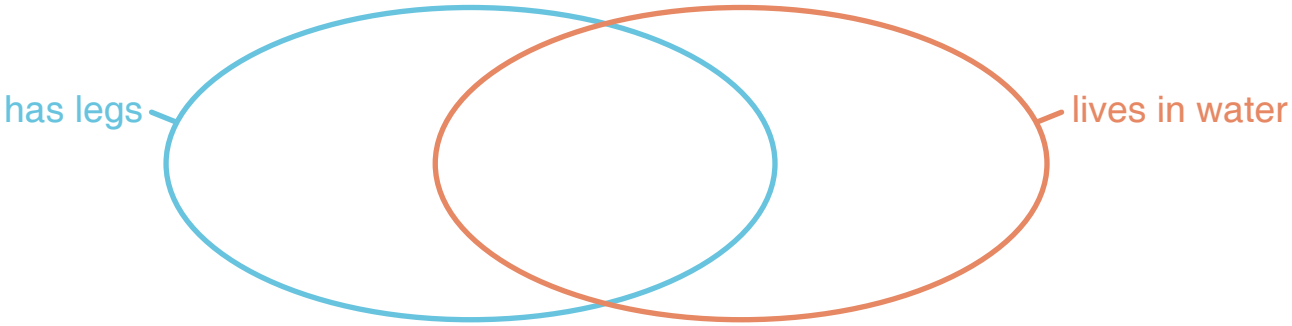

Lobster **98.** Fox **99.** Shark **100.** Cobra

Excerpt from Beast Academy 1B. (C) 2022 BeastAcademy.com

PRACTICE | Fill in the diagrams with the animals given.

Write the animals where they belong in the diagram.
You may write just the first letter of each animal to save room.

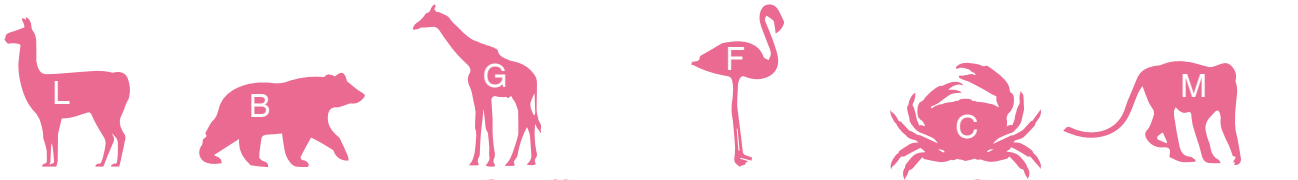

101.

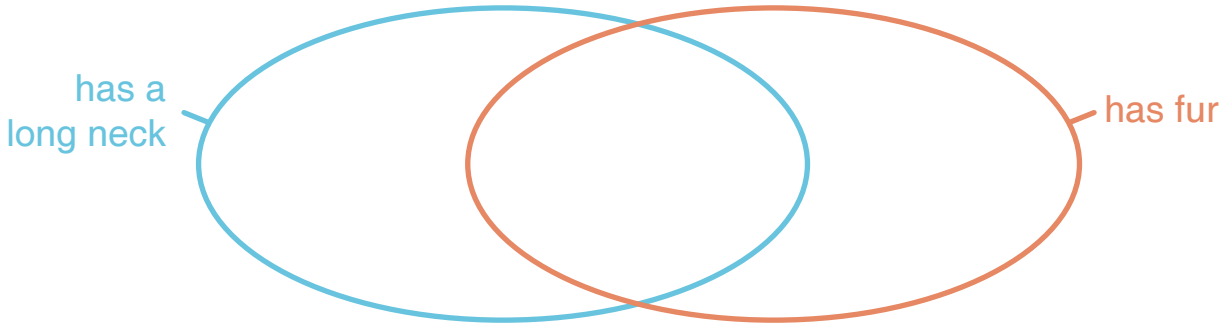

Llama **102.** Bear **103.** Giraffe **104.** Flamingo **105.** Crab **106.** Monkey

Write the animals where they belong in the diagram.
You may write just the first letter of each animal to save room.

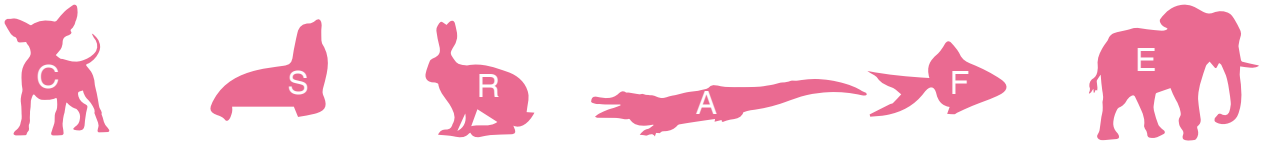

107.

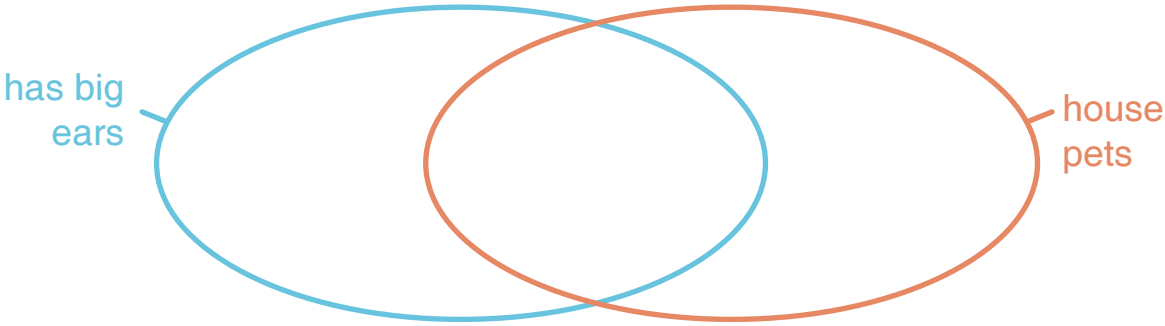

Chihuahua **108.** Seal **109.** Rabbit **110.** Alligator **111.** Fish **112.** Elephant

Excerpt from Beast Academy 1B. (C) 2022 BeastAcademy.com

PRACTICE | Fill in the circle diagrams below.

113.

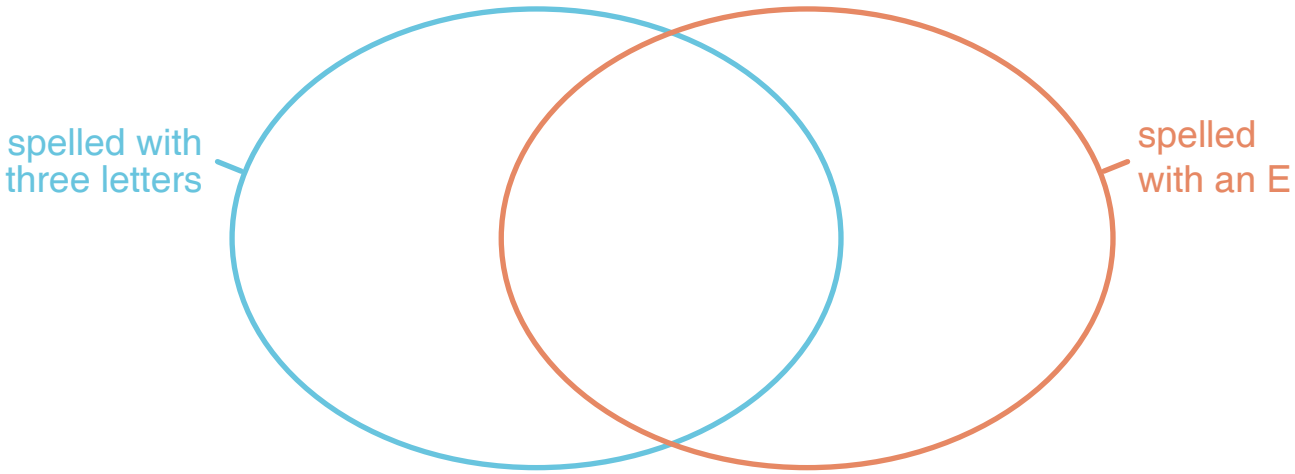

★ Place the numbers one, two, three, four, five, six, seven, eight, and nine in the diagram below. You may write the words or the numbers.

114.

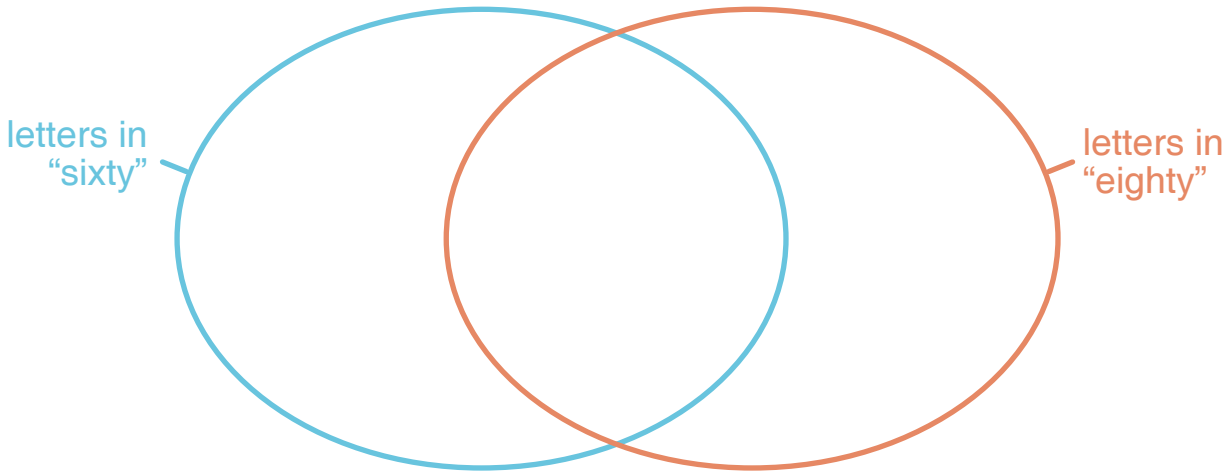

★ The numbers 60 (sixty) and 80 (eighty) are spelled with some of the same letters. Write the letters E, G, H, I, S, T, X, Y, and Z in the diagram below.

Excerpt from Beast Academy 1B. (C) 2022 BeastAcademy.com

PRACTICE | Fill in the circle diagrams below.

115.

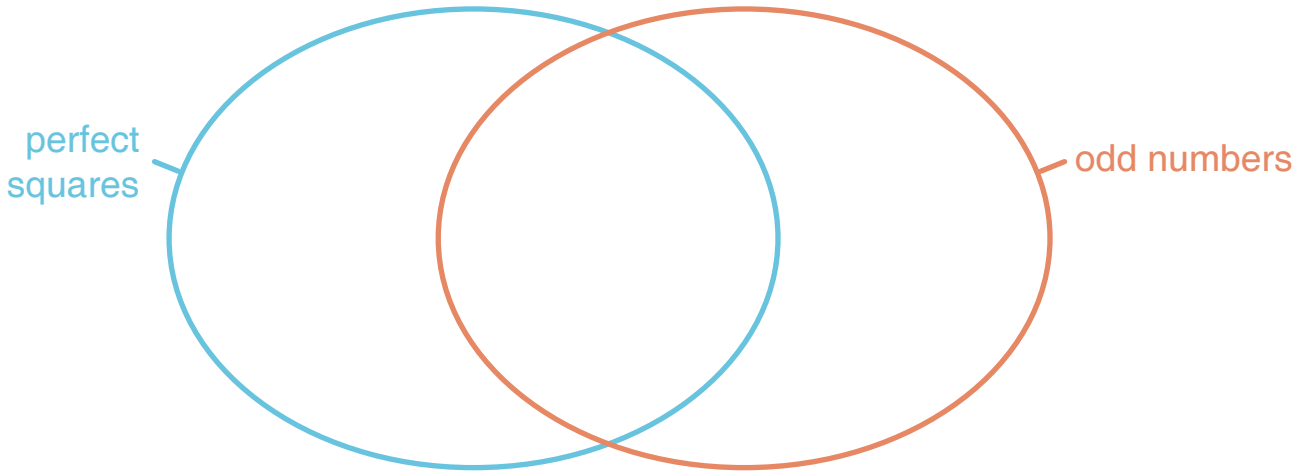

★ The numbers 1, 4, and 9 are all perfect squares. Place the numbers from 1 to 9 in the diagram below.

116.

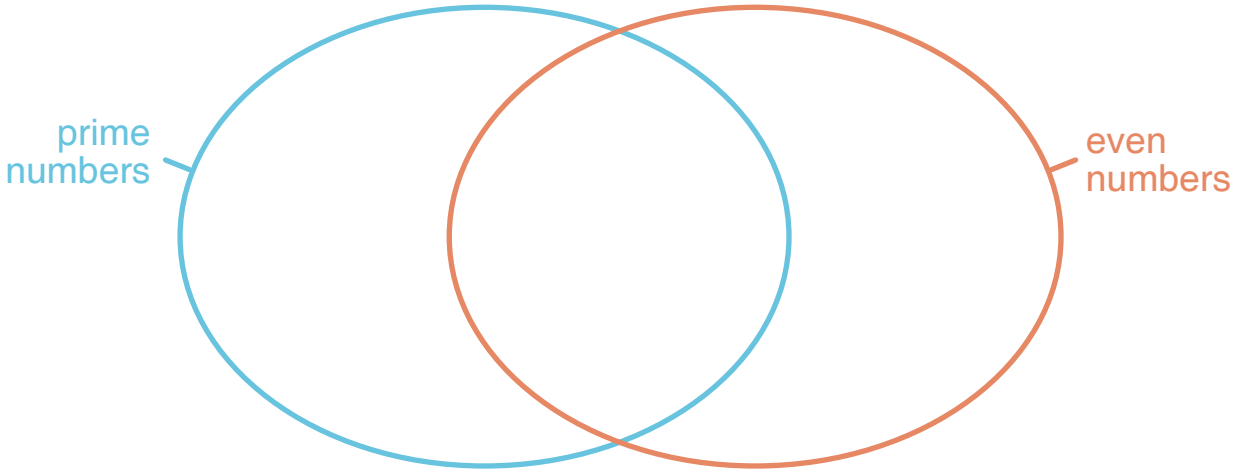

★ The numbers 2, 3, 5, and 7 are all prime numbers. Place the numbers from 1 to 9 in the diagram below.