Taxi Paths

Practice 2D: Chapter 12, pages 74-77

A **Taxi Path** connects two dots on a city grid. Starting at the dot in the top-left, the path can only go ***down*** or ***right*** to reach the dot in the bottom-right. The goal of a Taxi Path puzzle is to count the total number of possible paths on a given grid.

Use the extra diagrams below to help you count the number of Taxi Paths for the problems on pages 74-77 in Beast Academy 2D Practice.

10.

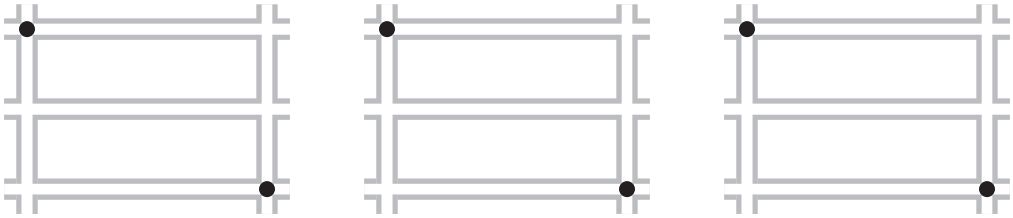

11.

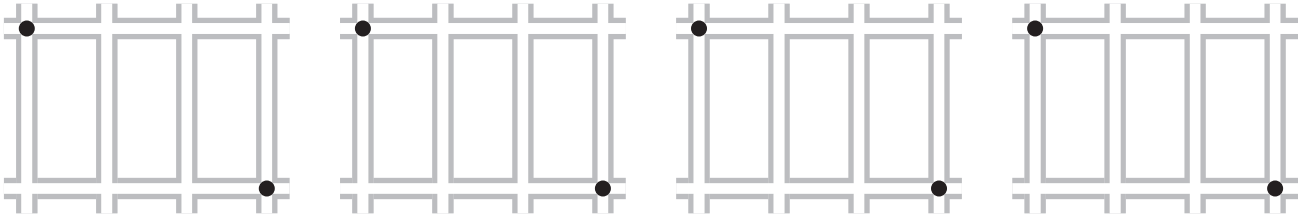

12.

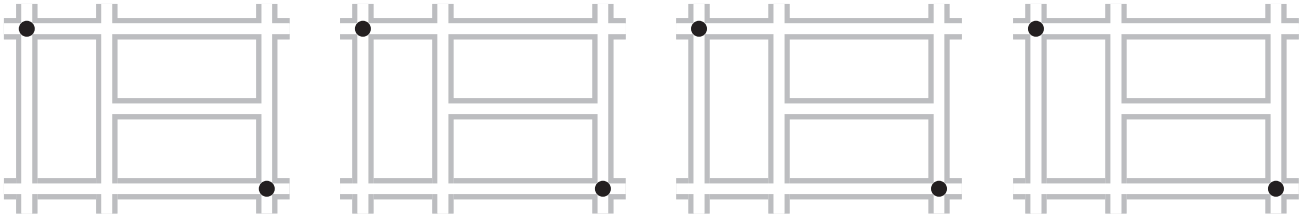

Taxi Paths

Practice 2D: Chapter 12, pages 74-77

Use the diagrams below to help you count the number of Taxi Paths in each grid.

13.

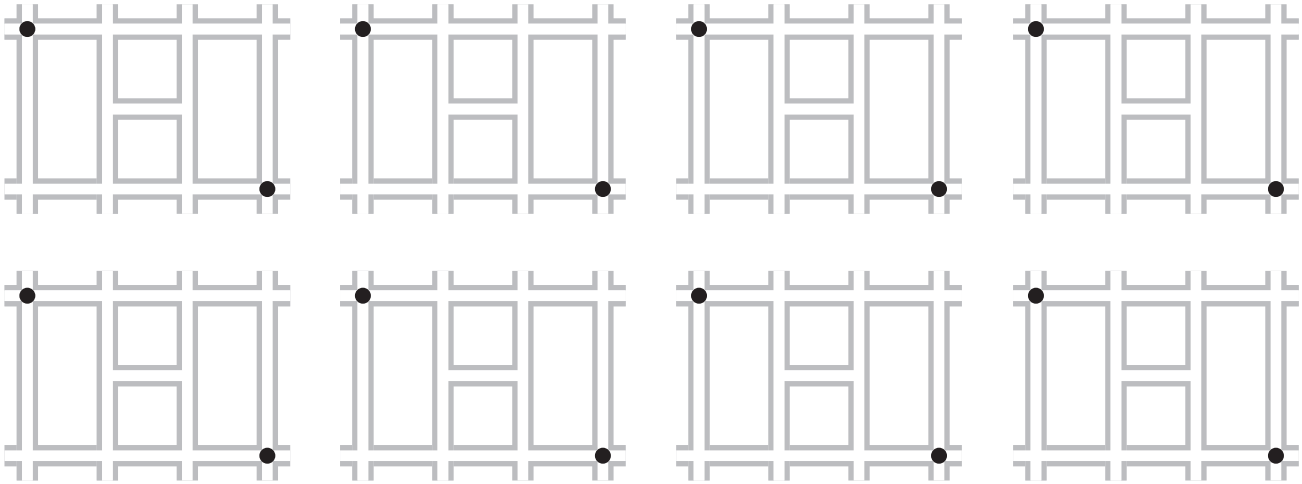

14.

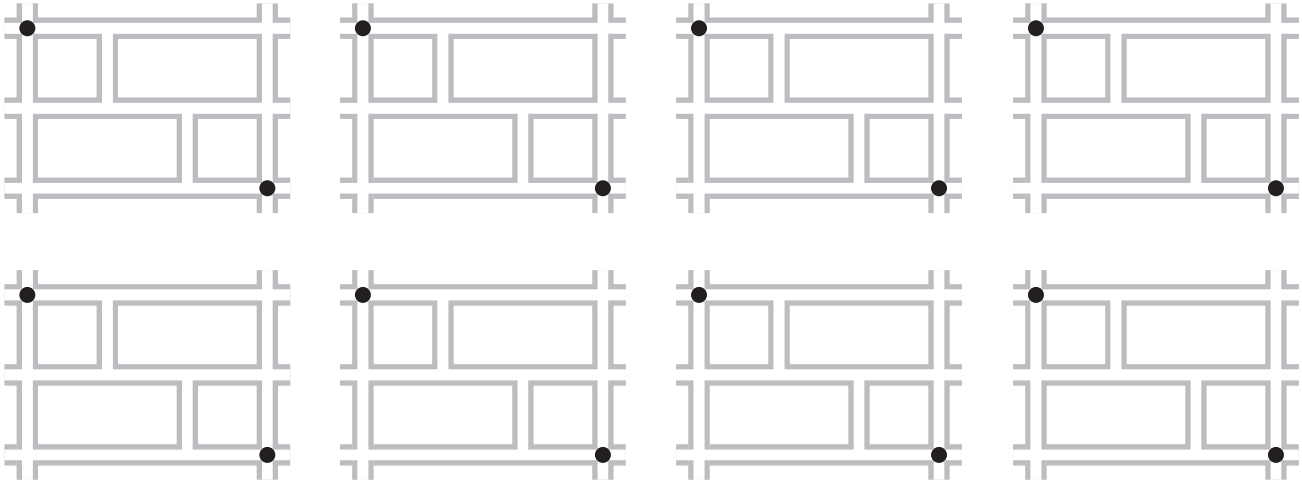

Taxi Paths

Practice 2D: Chapter 12, pages 74-77

Use the diagrams below to help you count the number of Taxi Paths in each grid.

15.

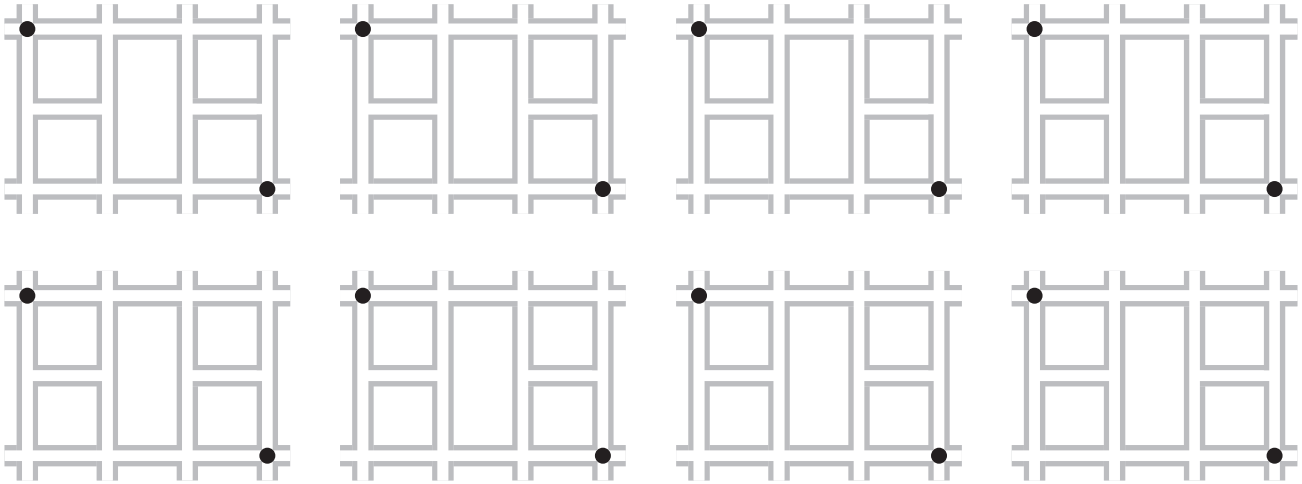

16.

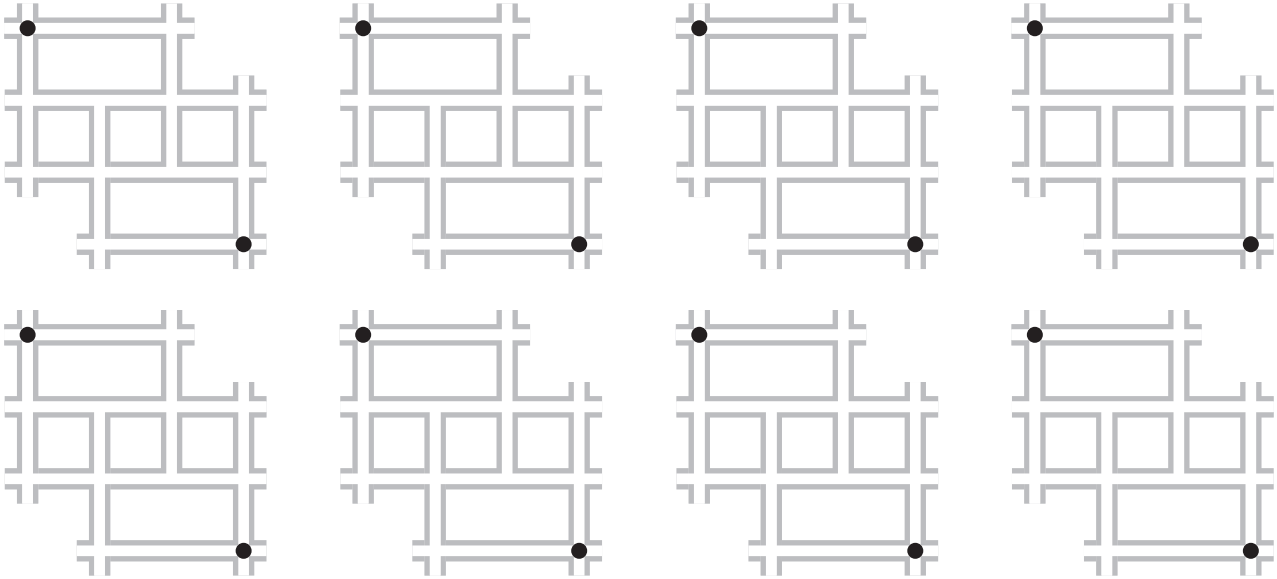